How Frogs Grow

A Reading A–Z Level C Leveled Book
Word Count: 48

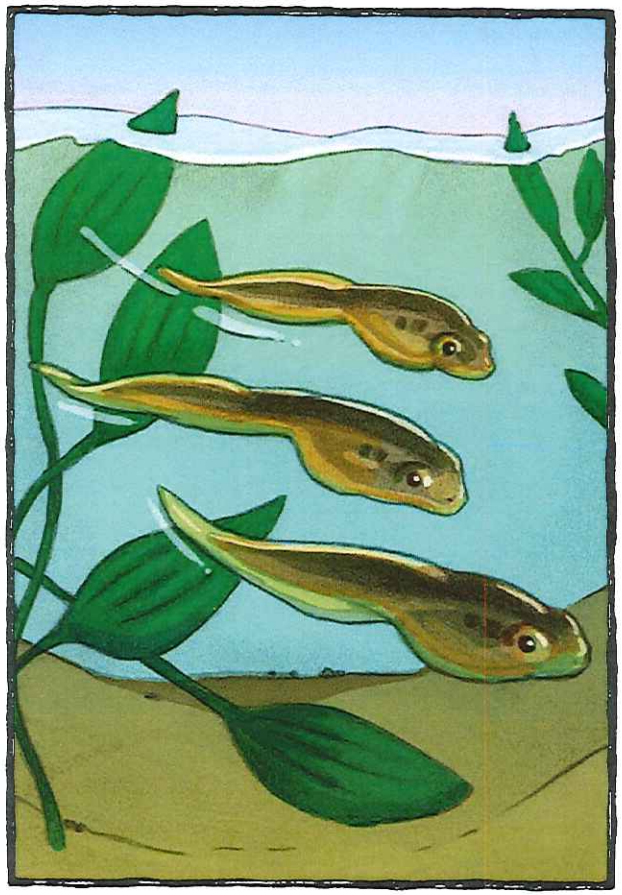

Reading a-z
Visit www.readinga-z.com
for thousands of books and materials.

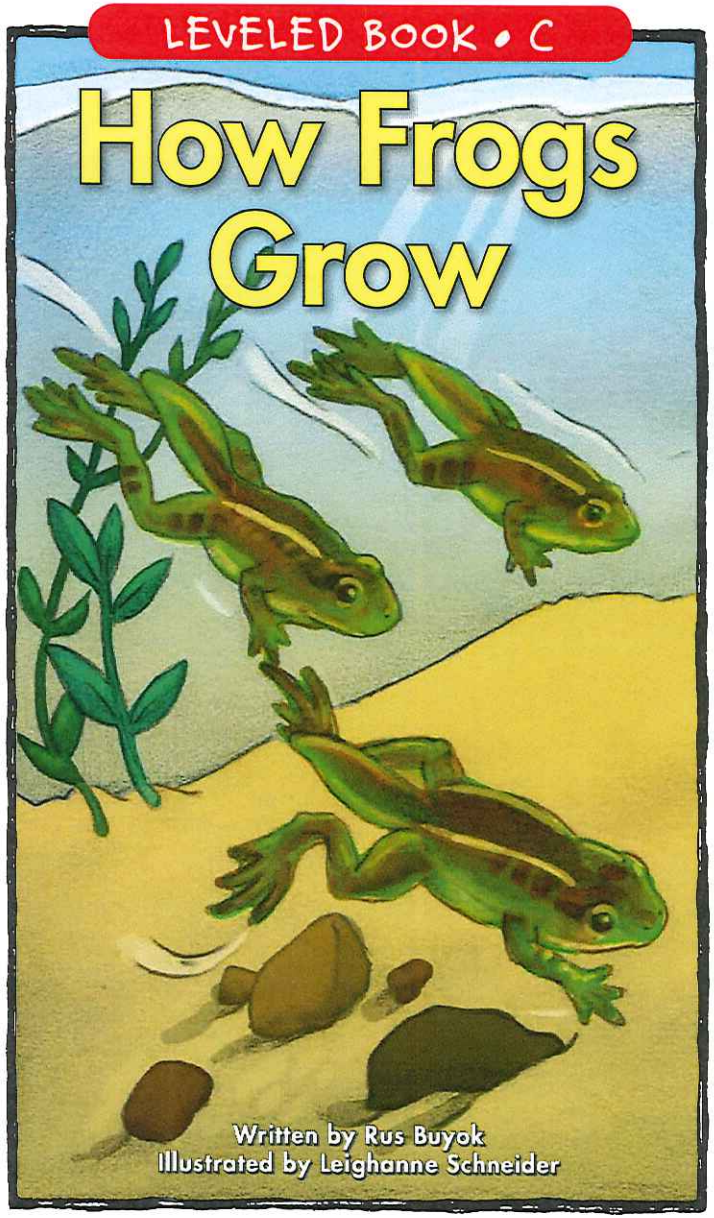

www.readinga-z.com

How Frogs Grow

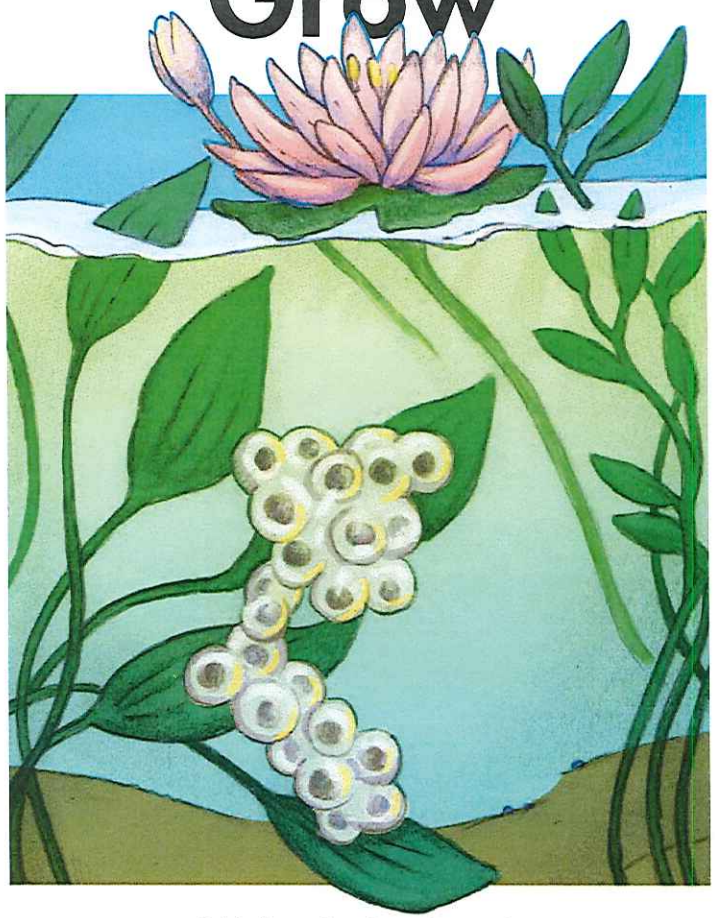

Written by Rus Buyok
Illustrated by Leighanne Schneider

www.readinga-z.com

How Frogs Grow
Level C Leveled Book
© Learning A–Z
Written by Rus Buyok
Illustrated by Leighanne Schneider

All rights reserved.

www.readinga-z.com

Correlation

LEVEL C	
Fountas & Pinnell	C
Reading Recovery	3–4
DRA	3–4

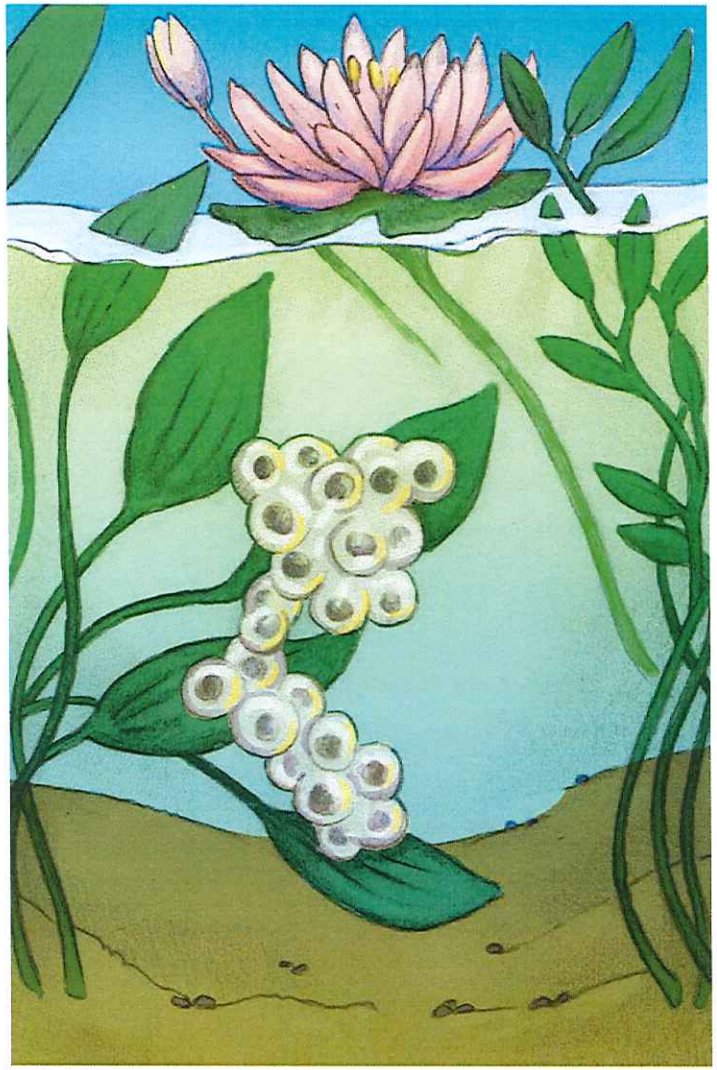

A frog lays eggs
in water.

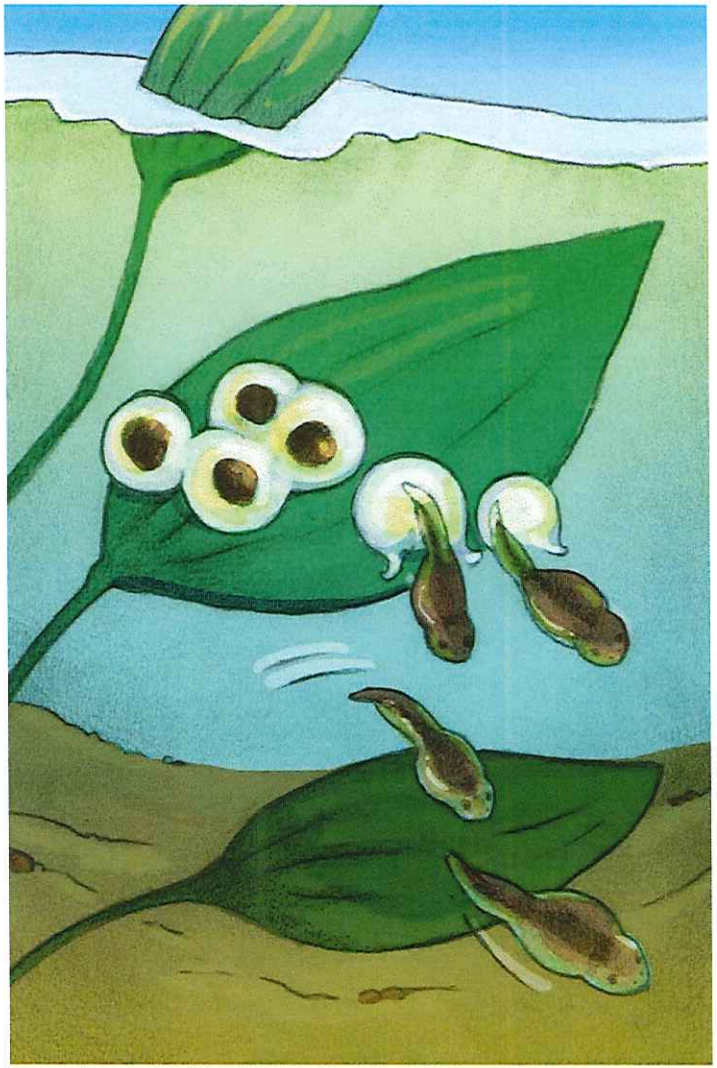

Tadpoles come out
of the eggs.

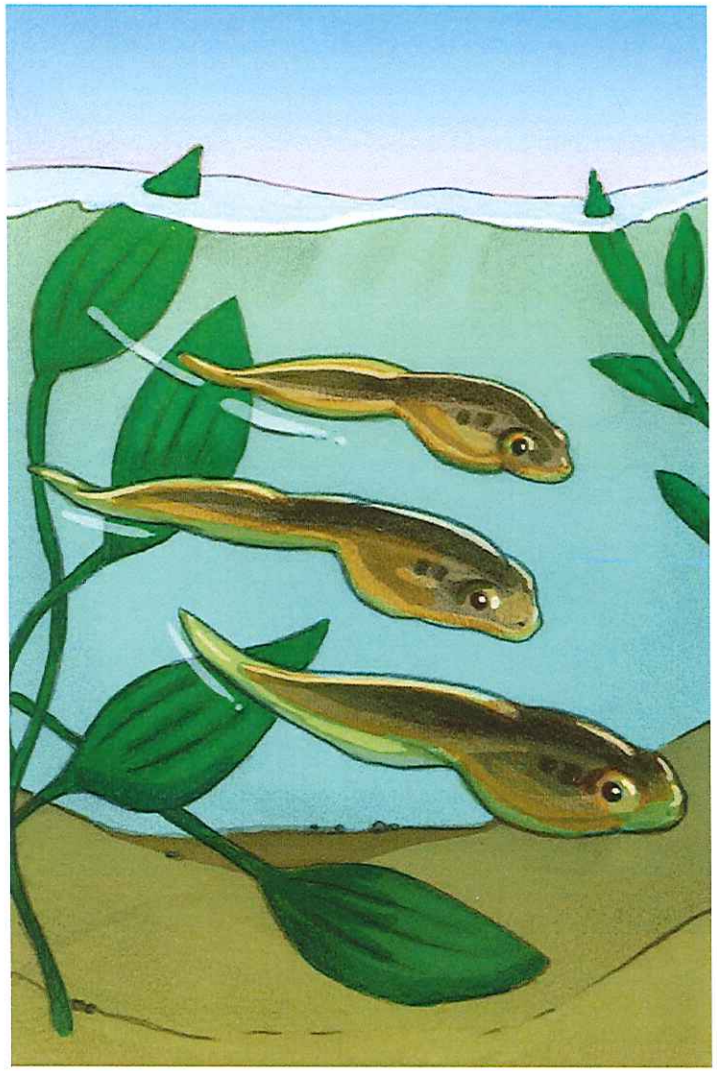

The tadpoles have long tails.

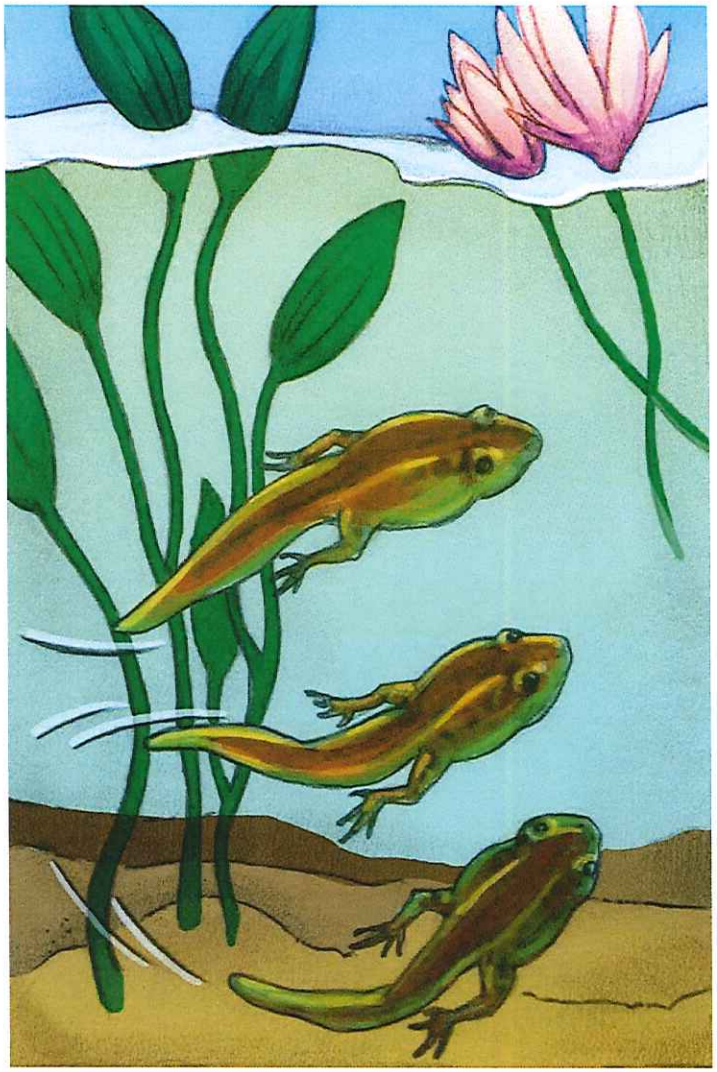

The tadpoles grow back legs.

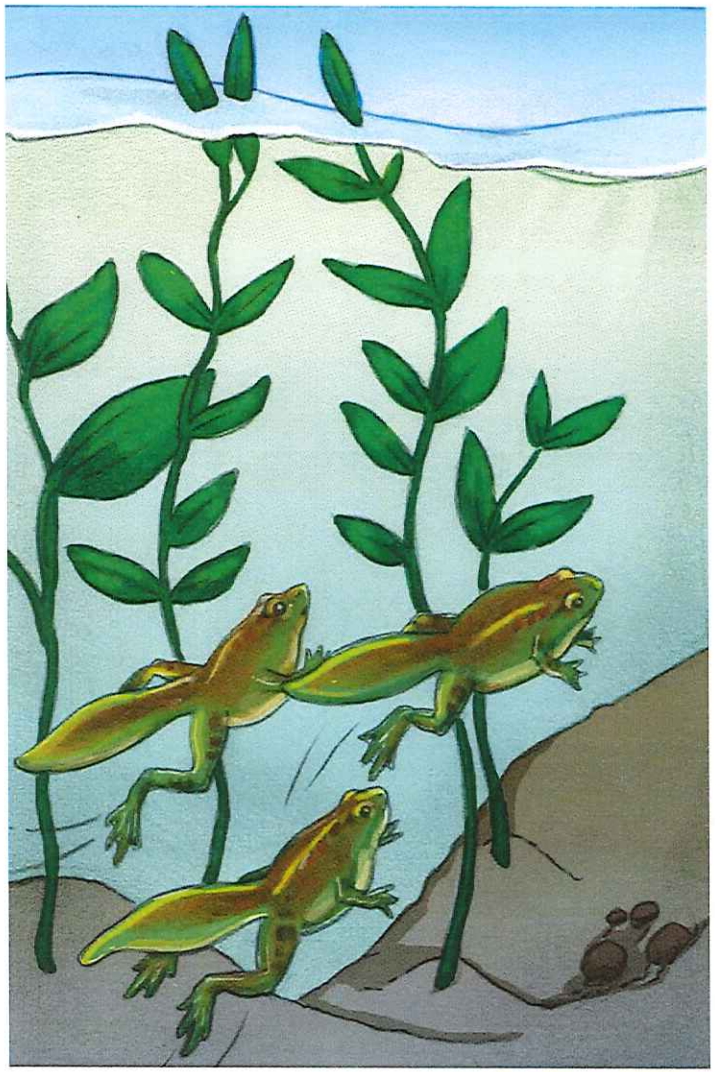

The tadpoles grow
front legs.

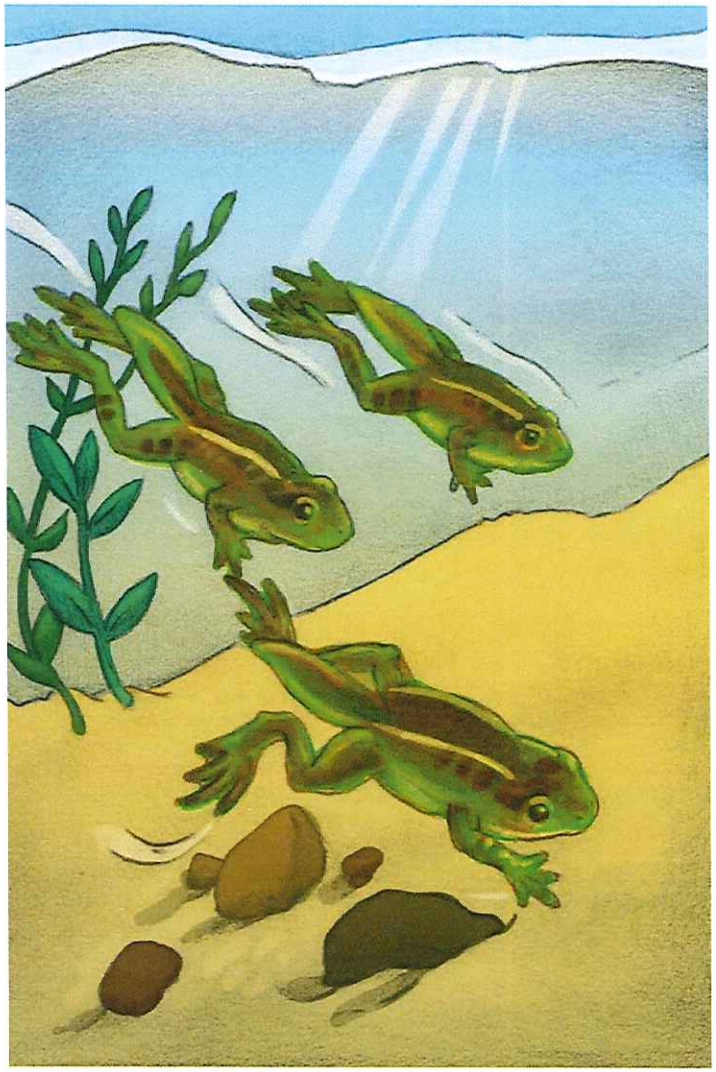

The tadpoles are
now froglets.

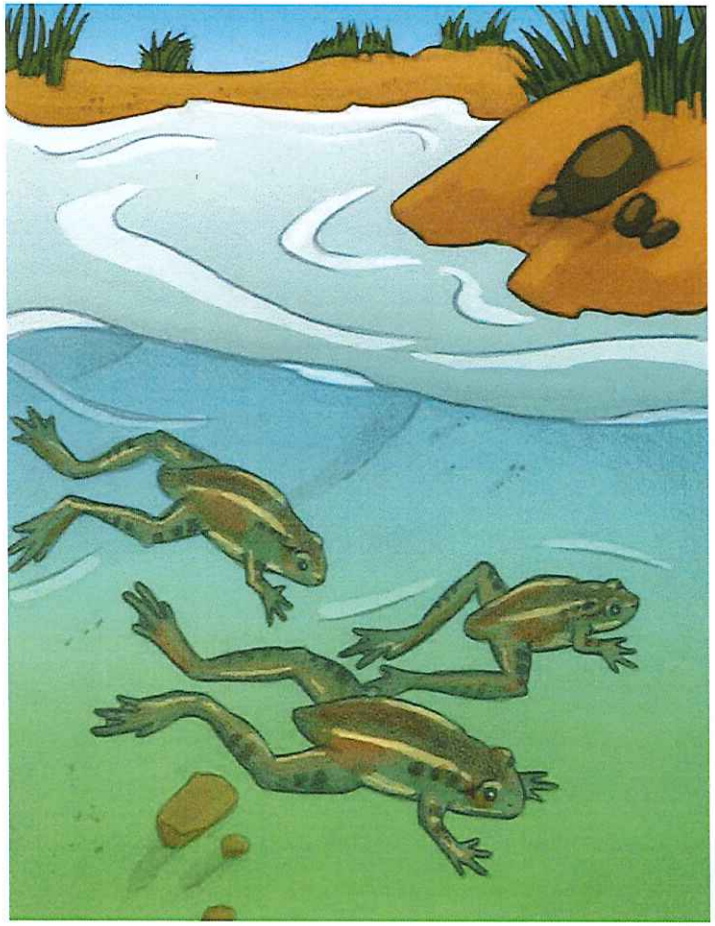

The froglets grow
and grow.

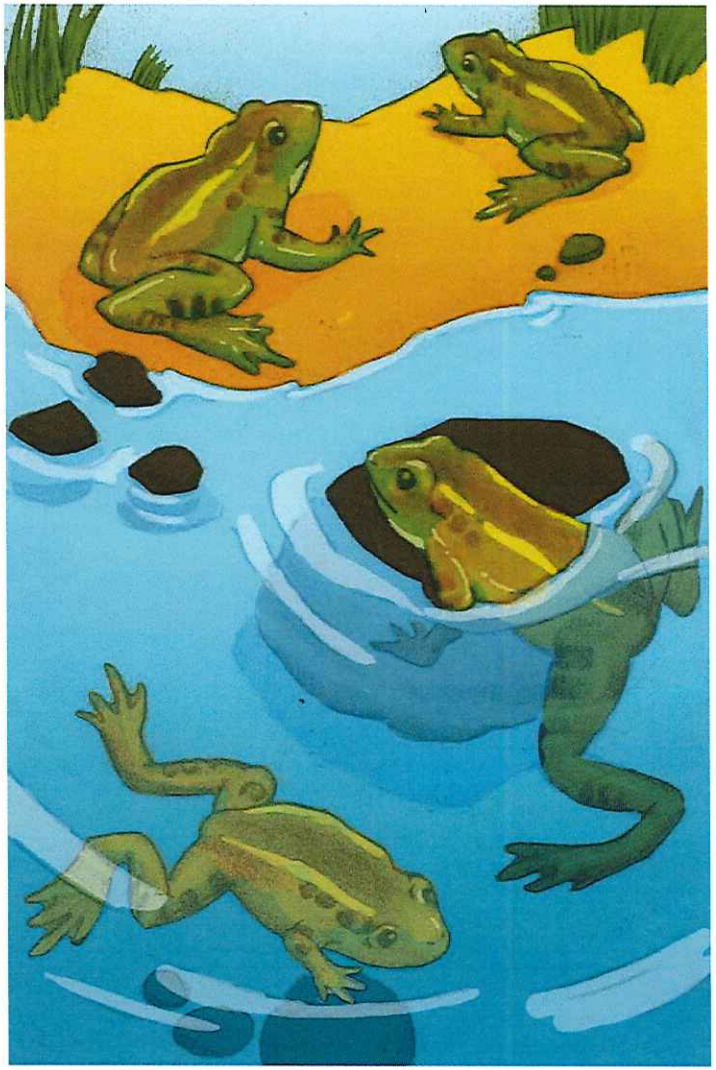

Their tails get smaller
and smaller.

The froglets are
now frogs.

How Frogs Grow Level C

Why do frogs lay their eggs in water?

Analyze

Reading a-z

How Frogs Grow Level C

How is a tadpole different from a frog?

Compare and Contrast

Reading a-z

How Frogs Grow Level C

Why did the author write this book?

Author's Purpose

Reading a-z

How Frogs Grow Level C

Imagine you are a froglet.

How do you feel about all the changes that are happening?

Create

Reading a-z

© Learning A–Z All rights reserved.

Name _____

Reading a-z

1.

2.

3.

4.

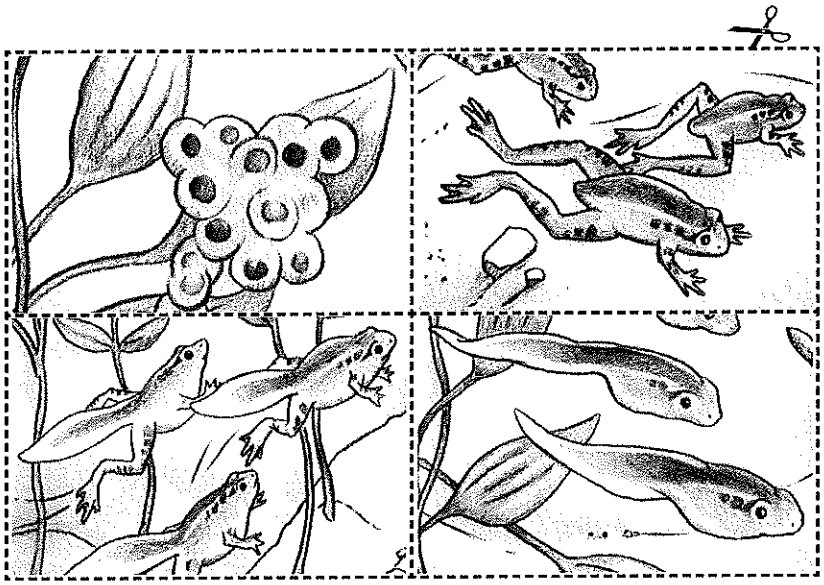

Instructions: Have students cut out the pictures and glue them in the correct order in the life cycle. Have them use the book *How Frogs Grow* to label the pictures: *eggs, tadpoles, froglets,* or *frogs.*

HOW FROGS GROW • LEVEL C • 1

SKILL: SEQUENCE EVENTS

© Learning A–Z All rights reserved.

Solve & Share Name _____

Lesson 7-3
More Joining

_____ and _____ is _____.

Directions Say: *Daniel sees 1 boat on the water. Then 4 more boats go out onto the water. How many boats are there in all?*

TEKS K.3A Model the action of joining to represent addition and the action of separating to represent subtraction. Also, K.3, K.3B. **Mathematical Process Standards** K.1C, K.1F, K.1G.

Digital Resources at PearsonTexas.com

Solve Learn Glossary Check Tools Games

Name _____

3

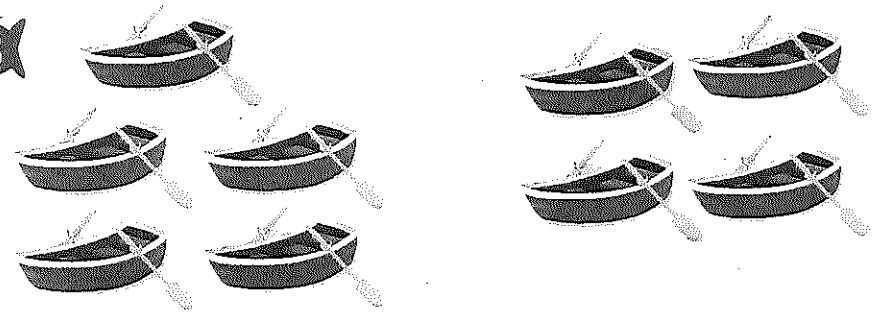

_____ and _____ is _____.

4

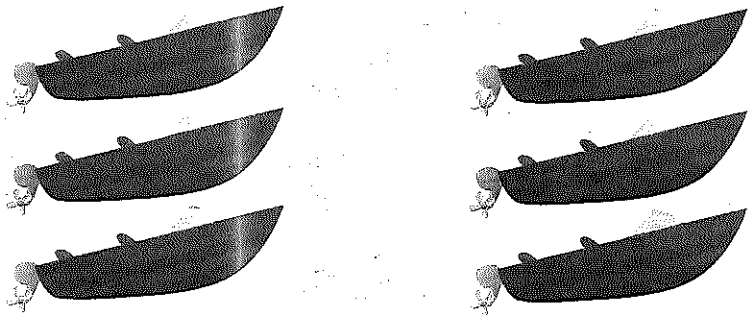

_____ and _____ is _____.

5

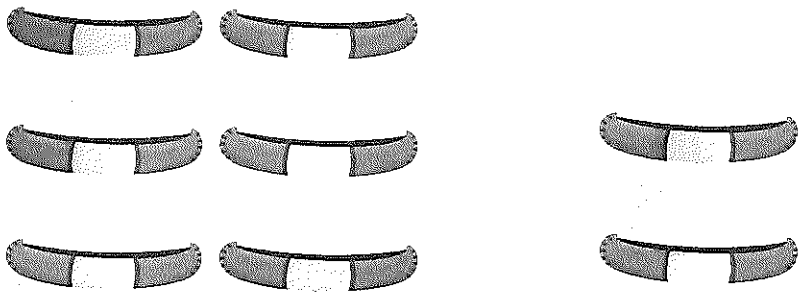

_____ and _____ is _____.

6

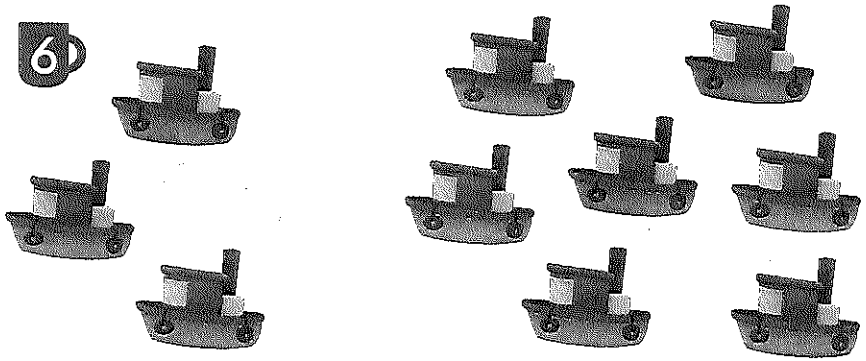

_____ and _____ is _____.

Directions Have students use connecting cubes to model joining the groups, and then write a sentence that tells how many in all.

3

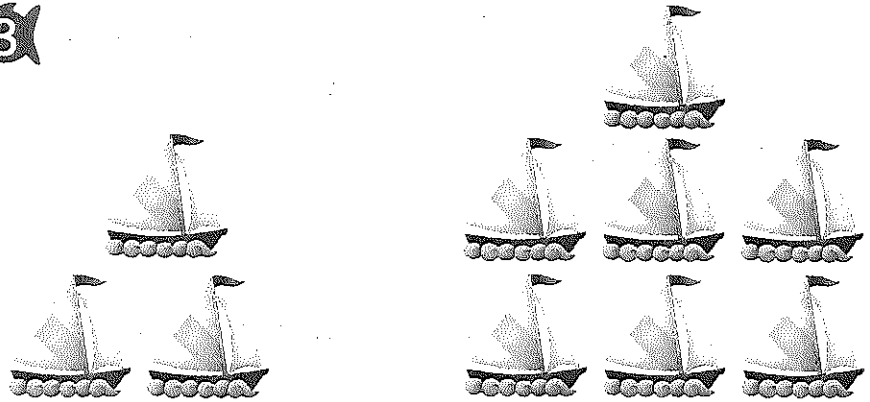

_____ and _____ is _____.

4

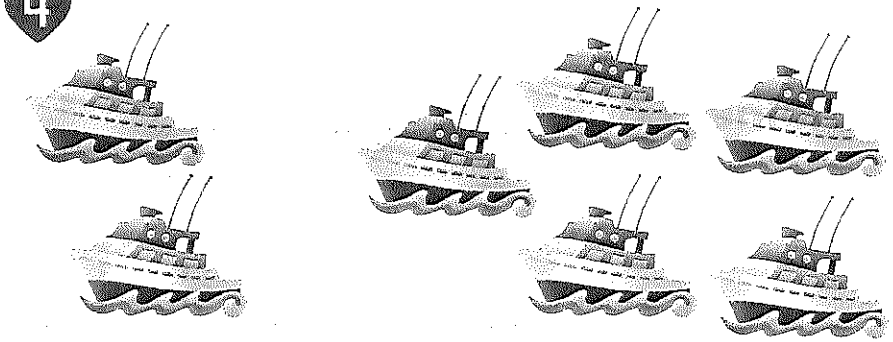

_____ and _____ is _____.

5

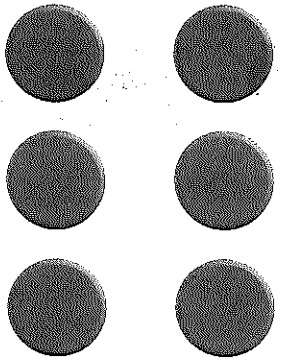

_____ and _____ is _____.

6

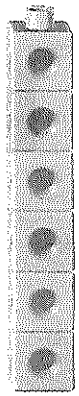

_____ and _____ is 6.

Directions Have students: 3 and 4 write the numbers that tell how many objects are in each group and how many there are in all; 5 listen to the story, draw the other group of counters, and then write a sentence to match the story. Say: *There are some boats in the water. 6 more boats come. There are 9 boats in all.* 6 draw 2 groups of connecting cubes that equal 6 connecting cubes when joined together, and then complete the sentence.